




ΔΗΜΟΤΙΚΟ ΣΧΟΛΕΙΟ .....

Όνομα: \_\_\_\_\_ Τάξη: \_\_\_\_\_

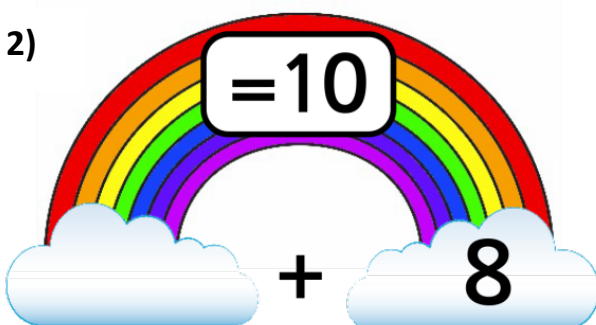
### Τα ζευγαράκια του 10

Γράψε τον αριθμό που λείπει ώστε η μαθηματική πρόταση να δίνει άθροισμα 10.

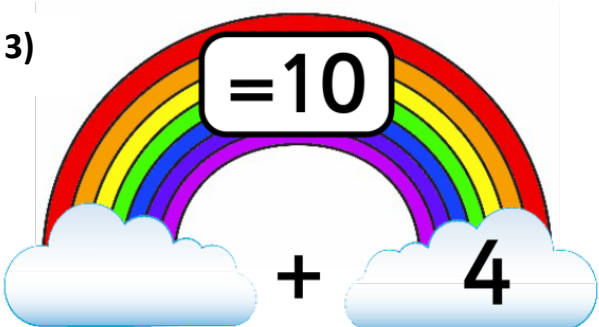
1)




2)



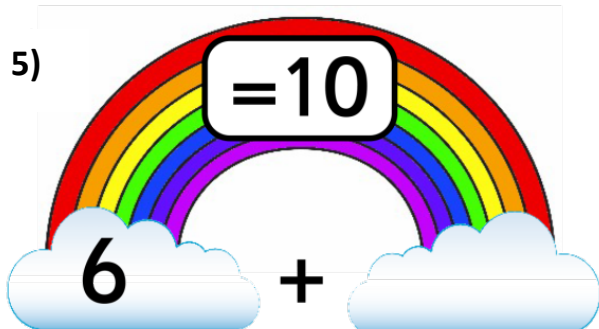
3)



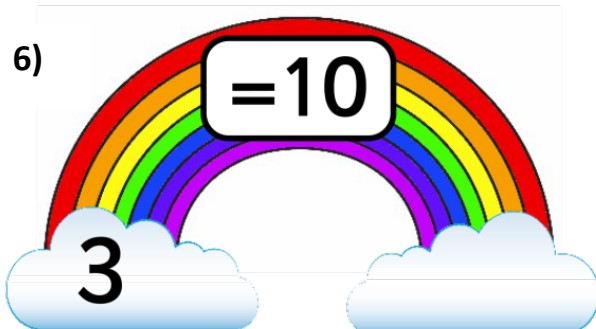
4)




5)



6)



7)



8)

